Date:_____

There are 9 flowers in a vase. If 2 flowers wilted, how many flowers are still fresh?

Picture

Equation

Ten Frame

Fact Family

_____ + _____ = _____

_____ + _____ = _____

_____ - _____ = _____

_____ - _____ = _____

Number Bond

Tally Mark

Number Line

0 1 2 3 4 5 6 7 8 9

Solve

3 + 4 = 6 + 1 = 12 - 5 = 10 - 3 =

www.Dhiyara.com

Date:_____

There are 7 apples on the table. If I eat 2 apples, how many apples are left on the table?

Picture

Equation

Ten Frame

Fact Family

_____ + _____ = _____

_____ + _____ = _____

_____ - _____ = _____

_____ - _____ = _____

Number Bond

Tally Mark

Number Line

0 1 2 3 4 5 6 7 8 9

Solve

3 + 2 = 1 + 4 = 10 - 5 = 8 - 3 =

www.Dhiyara.com

Date:_____

There were 8 birds in the tree. 3 birds flew away. How many birds are still in the tree?

Picture

Equation

Ten Frame

Fact Family

_____ + _____ = _____

_____ + _____ = _____

_____ - _____ = _____

_____ - _____ = _____

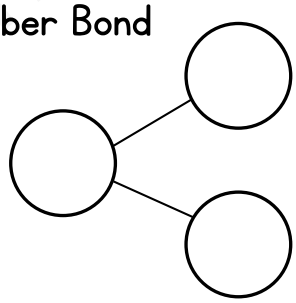

Number Bond

Tally Mark

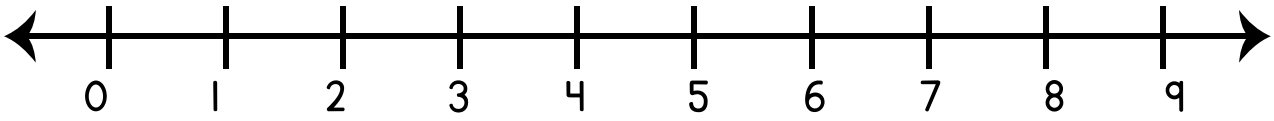

Number Line

Solve

5 + 0 = 2 + 3 = 8 - 3 = 6 - 1 =

www.Dhiyara.com

Date:_____

Dave has 5 apples, and his friend gives him 3 more. How many apples does Dave have now?

Picture

Equation

Ten Frame

Fact Family

_____ + _____ = _____

_____ + _____ = _____

_____ - _____ = _____

_____ - _____ = _____

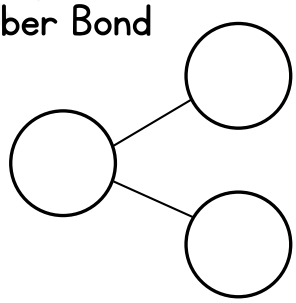

Number Bond

Tally Mark

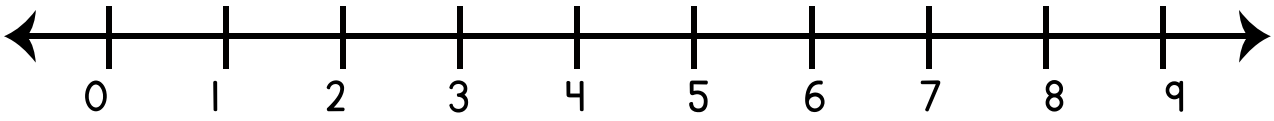

Number Line

Solve

4 + 4 = 2 + 6 = 14 - 6 = 16 - 8 =

www.Dhiyara.com

Date:_____

Emma had 9 balloons, but 4 of them popped. How many balloons does she have left?

Picture

Equation

Ten Frame

Fact Family

_____ + _____ = _____

_____ + _____ = _____

_____ - _____ = _____

_____ - _____ = _____

Number Bond

Tally Mark

Number Line

0 1 2 3 4 5 6 7 8 9

Solve

2 + 3 = 0 + 5 = 11 - 6 = 9 - 4 =

www.Dhiyara.com

Date:_____

Noah has 4 toy cars. His mom buys him 3 more. How many toy cars does Noah have now?

Picture

Equation

Ten Frame

Fact Family

_____ + _____ = _____

_____ + _____ = _____

_____ - _____ = _____

_____ - _____ = _____

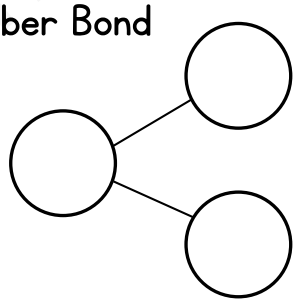

Number Bond

Tally Mark

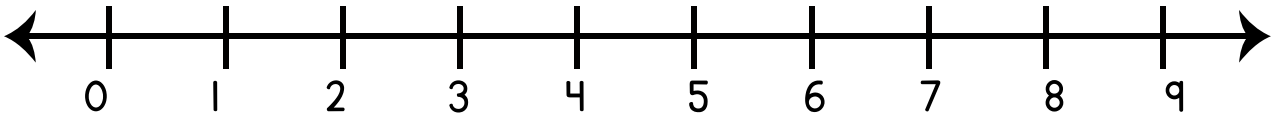

Number Line

Solve

4 + 3 = 5 + 2 = 11 - 4 = 10 - 3 =

www.Dhiyara.com

Date:_____

There are 12 chairs in the classroom, but 3 chairs are broken. How many chairs are still good to use?

Picture

Equation

Ten Frame

Fact Family

_____ + _____ = _____

_____ + _____ = _____

_____ - _____ = _____

_____ - _____ = _____

Number Bond

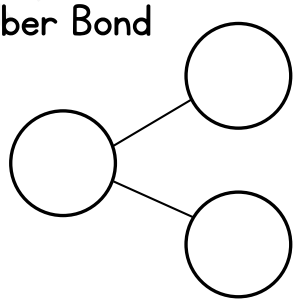

Tally Mark

Number Line

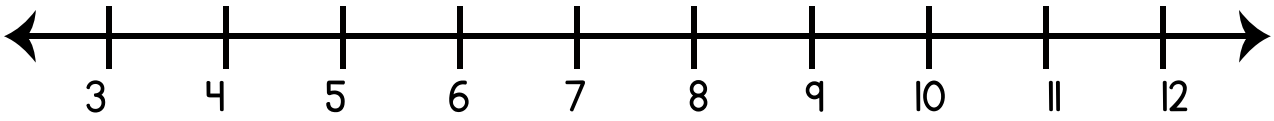

Solve

6 + 3 = 5 + 4 = 11 - 2 = 9 - 0 =

www.Dhiyara.com

Date:_____

A frog had 6 bugs, but it ate 2. How many bugs does the frog have now?

Picture

Equation

Ten Frame

Fact Family

_____ + _____ = _____

_____ + _____ = _____

_____ - _____ = _____

_____ - _____ = _____

Number Bond

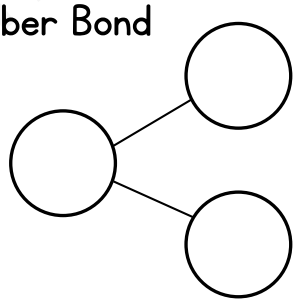

Tally Mark

Number Line

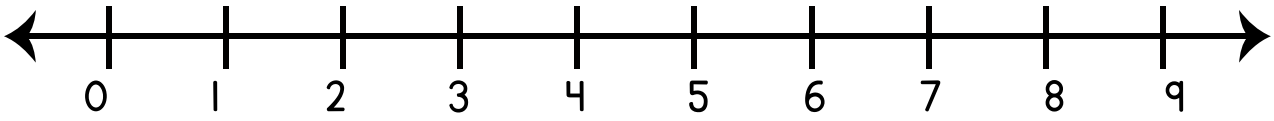

Solve

4 + 0 = 1 + 3 = 14 - 10 = 6 - 2 =

www.Dhiyara.com

Date:_____

There were 15 books on the shelf, but 6 fell on the floor. How many books are still on the shelf?

Picture

Equation

Ten Frame

Fact Family

_____ + _____ = _____

_____ + _____ = _____

_____ - _____ = _____

_____ - _____ = _____

Number Bond

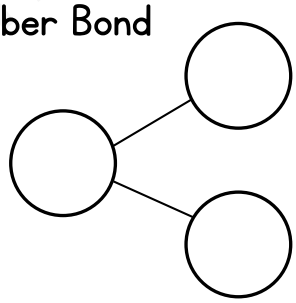

Tally Mark

Number Line

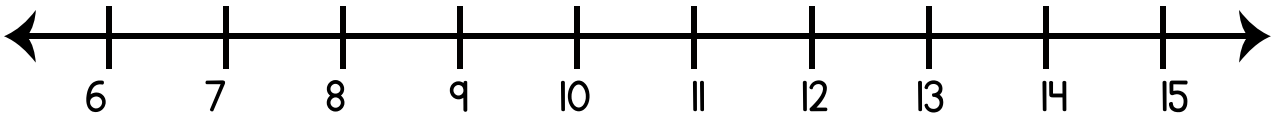

Solve

4 + 5 2 + 7 = 14 - 5 = 11 - 2 =

www.Dhiyara.com

Date:_____

There were 11 ducks swimming in a pond. 4 ducks flew away. How many ducks are still in the pond?

Picture

Equation

Ten Frame

Fact Family

_____ + _____ = _____

_____ + _____ = _____

_____ - _____ = _____

_____ - _____ = _____

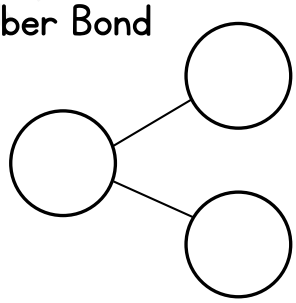

Number Bond

Tally Mark

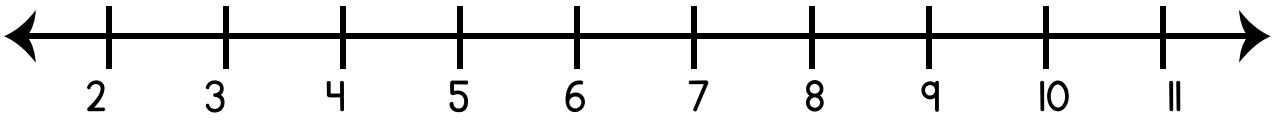

Number Line

Solve

4 + 3 = 1 + 6 = 14 - 7 = 9 - 2 =

www.Dhiyara.com